DEPARTMENT OF CIVIL ENGINEERING
GOVERNMENT POLYTECHNIC,BALASORE
SUBJECT- STRUCTURAL MECHANIC
SEMESTER -3RD SEM (CIVIL ENGG.)
BY-FRANKAN KUMAR BASA
QUSTION BANK

SHORT QUESTION :-

1.What is Volumetric Strain ?
2.What is Compressive Strain?
3.Write Bulk Modulus elasticity?
4.What is Poisson ratio?
5.Write Hooke's Law?
6. Define strain energy and Modulus of resilience. ?
7. Calculate Modulus of rigidity for a member having $E=2\times10^5$ N/mm^2 and $\mu=0.25$?
8. Define volumetric strain along with its expression ?
9. Give relation between average and maximum shear stress for rectangular and circular cross-section ?
10. Along with expression define slenderness ratio ?
11. Define a point of contra flexure?
12.A simply supported beam of span Lm has to carry a u.d.l. of w kN/m throughout the span. Calculate maximum S.F. and B.M. induced ?
13.State any four assumptions made in the theory of simple bending ?
14. Sketch shear stress distribution diagram for hollow rectangular section ?
15.Define effective length of column and slenderness ratio ?
16. For any two condition of column state effective length ?
17. Define M.I. giving its S.I. unit
18. State the M.I. of a triangular section about its horizontal axis passing through C.G.
19.Define elasticity and elastic limit.
20. Define shear stress and shear strain.

LONG QUESTION :-

1. Along with expression state parallel axis theorem and perpendicular axis theorem ?
2.Determine MI about both the axis for a semicircle and quarter circle having 300 mm as diameter ?
3.

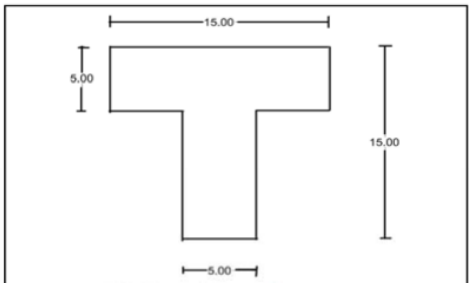

Calculate the moment of inertia of a T-section about both the axis passing through the centre of gravity for centre of gravity for a section as shown in Figure ?

All dimensions are in mm
Fig

4.

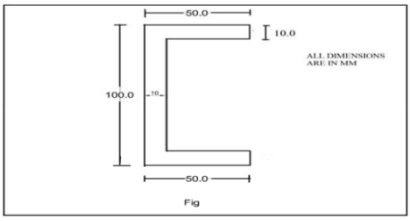

Calculate MI for following section ?

Fig

5. A circular bar of 20 mm diameter and 3m long is subjected to a tensile load of 50Kn shows an elongation of 65mm. Determine stress, stain and Modulus of elasticity ?

6. A bar 4m long is fixed at one end and there is a gap of 2mm between the other end and the support. Calculate the stress induced if it is heated through i) 25^0 c and ii)50^0 c if $\alpha = 12\times10^{-6}$ /^{0} c?

7.

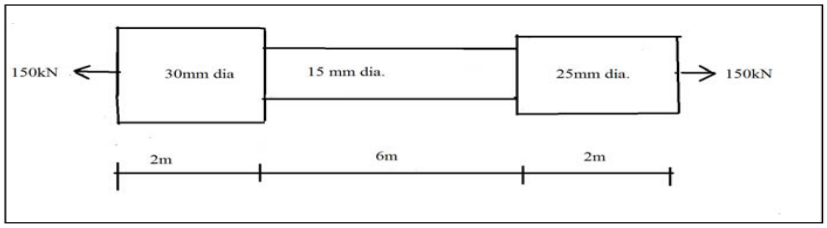

A bar having cross section as given in fig is subjected to a tensile load of 150kN Calculate the change in length of each part along with the total change in length if $E=2\times10^5$ N/mm^2 ?

8. For a certain material if $E=2\times10^5$ N/mm^2 and $G=8\times10^4$ N/mm^2 , determine μ and K ?

9. A cube of 120mm side is subjected to a direct load of 48 kN on all faces. Determine change in volume if E=200Gpa and 1/m=0.25?

10.

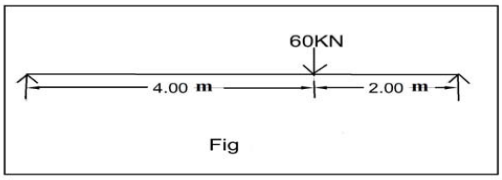

Draw S.F.D. and B.M.D. for a simply supported beam as shown in figure ?

Fig

11. A cast iron column 4m long with both ends fixed carries a safe compressive load of 800 KN. Using Euler's equation, calculate the diameter of column. Take $E=2X10^5$ N/mm^2 and Factor of safety = 4.?

12. A 3m long hollow circular column with 200 mm as external diameter and 150mm as internal diameter is fixed at both the ends. Determine the Rankine's crippling load if α = and fc=320N/mm ?

13. A simply supported beam 150×300 mm deep has span of 4m.It carries u.d.l. of 10kN/m throughout the span. Find minimum and maximum stresses induced in the section ?

14. A steel column 30mm in diameter has to carry a load of 250 kN with one end fixed and other end hinged. Determine the length of column using Euler's formula. Take $E=2\times10^5$ N/mm^2 ?

15.In a biaxial stress system, the stresses along two perpendicular directions 70N/mm^2 tensile in nature and 40 N/mm^2 compressive in nature.Calculate the strains along these two directions. Consider E=200Gpa and μ=0.25?